Order of Operators - Questions

Key Stage 2: 2004 Paper A

1.

21 Calculate **900 ÷ (45 × 4)**

21

1 mark

Key Stage 2: 2007 Paper B

1.

19 Calculate **1.2 × (1.3 + 1.4) × 1.5**

19

1 mark

Key Stage 2: 2008 Paper B

1.

19 How much less than 1000 is **9.7 × 9.8 × 9.9**?

19

1 mark

Key Stage 2: 2012 Paper B

1.

21 Write the missing number to make this calculation correct.

$$(18 + \boxed{}) \times 32 = 777.6$$

21

1 mark

Key Stage 2: 2013 Paper B

1.

20 Calculate **(47.9 + 71.8) ÷ (6.65 × 2)**

$\boxed{}$

20

1 mark

Key Stage 2: 2014 Paper A

1.

10 Write the missing numbers to make these calculations correct.

200 × ☐ − 200 = 200 10a

1 mark

(100 − ☐) × 100 = 100 10b

1 mark

Key Stage 2: 2014 Paper B

1.

6 In these calculations, each missing sign is a **+** or a **−**

Write the missing signs in the circles.

8 ◯ 7 ◯ 6 ◯ 5 = 2 6a

1 mark

8 ◯ 7 ◯ 6 ◯ 5 = 4 6b

1 mark

Key Stage 2: 2014 Paper B

2.

21 Amy thought of a number.

She added 0.5 to her number and then doubled the result.

Then she subtracted 0.5 and doubled the new result.

Her final answer was 61

What number did Amy start with?

Show your working

21i

21ii

2 marks

Key Stage 2: Paper 1 Arithmetic - Sample

1.

3 $120 - 15 \times 5 =$

1 mark

Key Stage 2: 2016 Paper 1 Arithmetic - Sample

1.

31 $20 - 4 \times 2 =$

1 mark

Key Stage 2: 2016 Paper 1 Arithmetic

1.

36	$60 - 42 \div 6 =$	1 mark

Key Stage 2: 2017 Paper 1 Arithmetic

1.

14	$50 + (36 \div 6) =$	1 mark

Key Stage 2: 2018 Paper 1 Arithmetic

1.

32	$9^2 - 36 \div 9 =$	1 mark

Key Stage 2: 2019 Paper 1 Arithmetic

1.

15	$60 \div (30 - 24) =$	1 mark